Multiplication sentences

Grade 2 Multiplication Worksheet

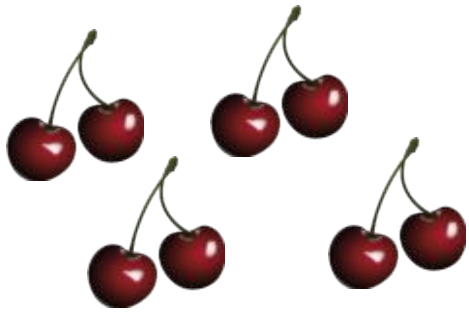

Circle the equation that describes the group of objects.

5 x 5 = 4 x 2 =

4 x 4 = 2 x 6 =

How many cherries are there? ____

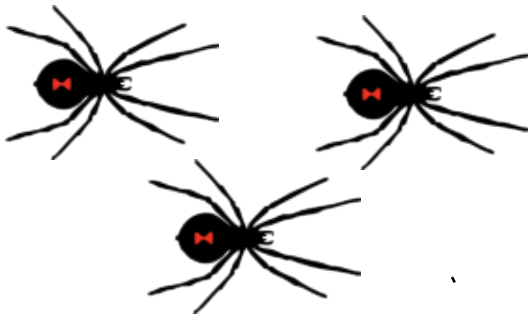

2 x 2 = 5 x 4 =

3 x 8 = 4 x 8 =

How many spider legs are there? ____

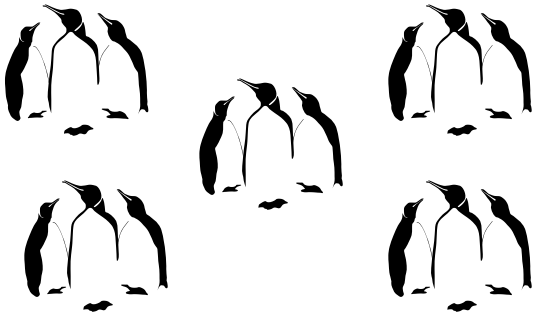

5 x 3 = 7 x 3 =

3 x 2 = 2 x 4 =

How many penguins are there? ____

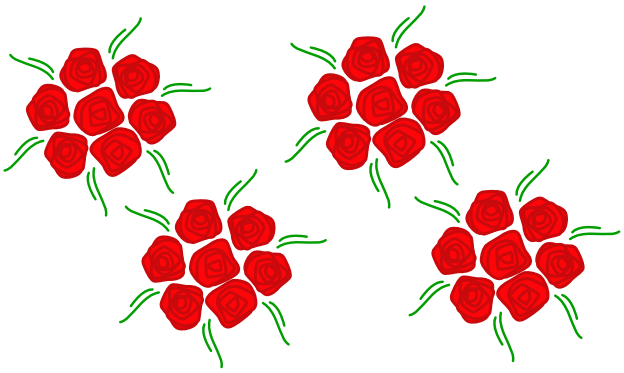

2 x 7 = 4 x 7 =

7 x 5 = 4 x 4 =

How many roses are there? ____

Multiplication sentences

Grade 2 Multiplication Worksheet

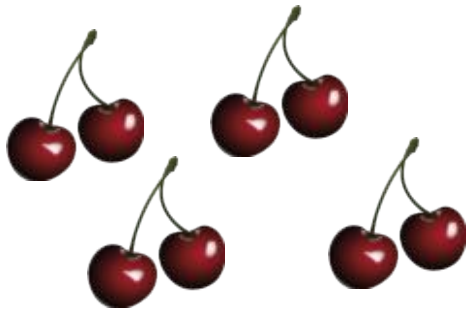

Circle the equation that describes the group of objects.

5 x 5 = 4 x 2 =

4 x 4 = 2 x 6 =

How many cherries are there? 8

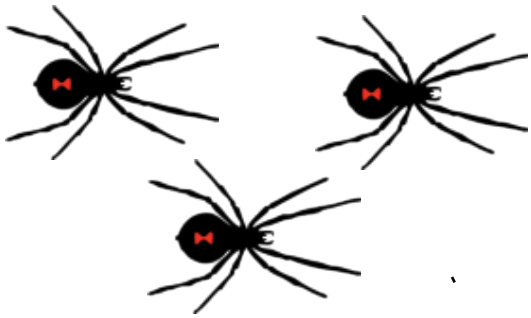

2 x 2 = 5 x 4 =

3 x 8 = 4 x 8 =

How many spider legs are there? 24

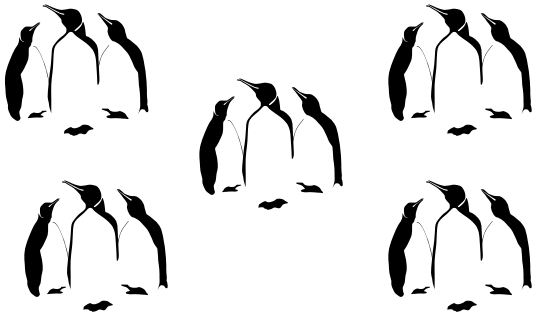

5 x 3 = 7 x 3 =

3 x 2 = 2 x 4 =

How many penguins are there? 15

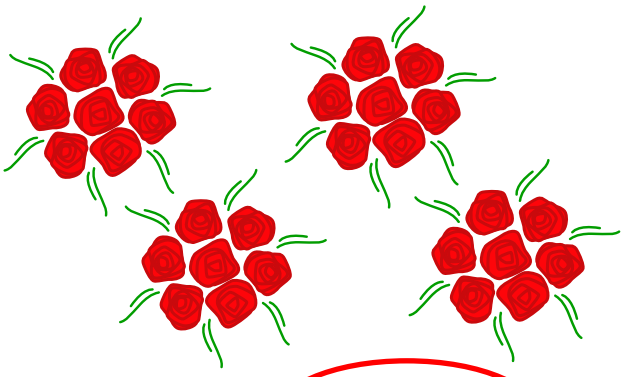

2 x 7 = 4 x 7 =

7 x 5 = 4 x 4 =

How many roses are there? 28